Numicon Shapes Numeral Formation and Representation 1 to 5 Activity

Practise forming the numerals 1, 2, 3, 4 and 5. Then, find the Numicon Shape which represents the number and match it to the numeral.

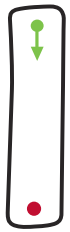	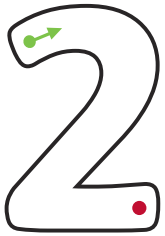	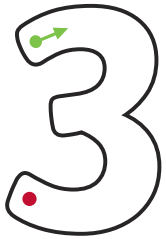	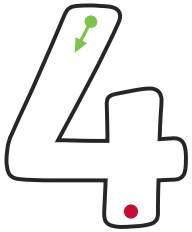	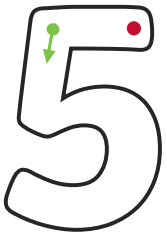

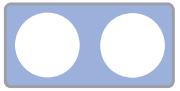	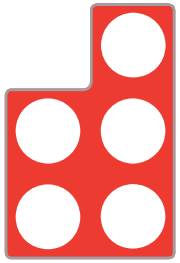	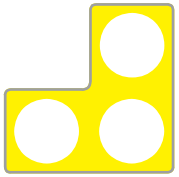	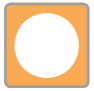	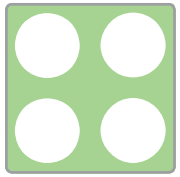

visit twinkl.com
visit oxfordprimary.co.uk/numicon-apparatus

Numicon is a registered trade mark © Oxford University Press.